# Number Bonds to 20

Can you find the missing number bond to make 20?

5

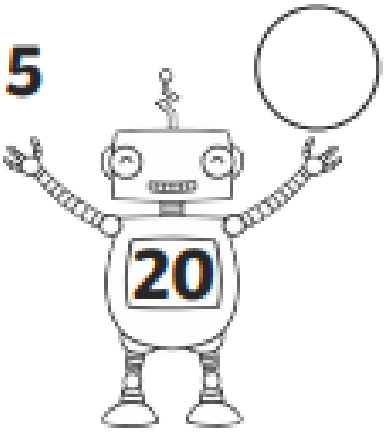


13

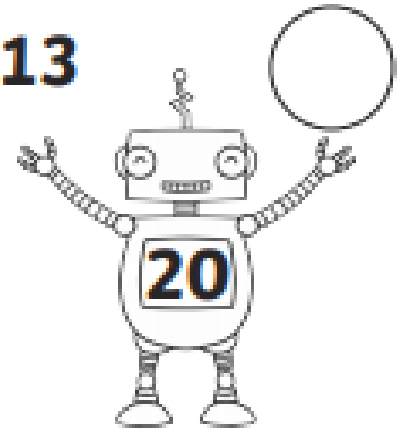


10

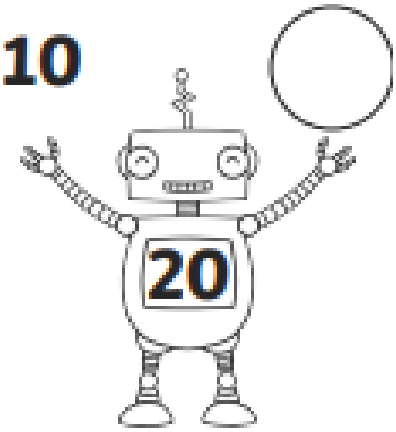


14

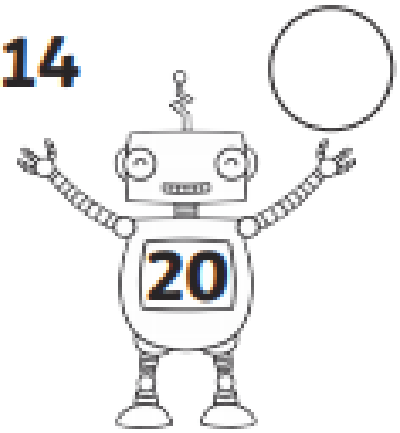


3

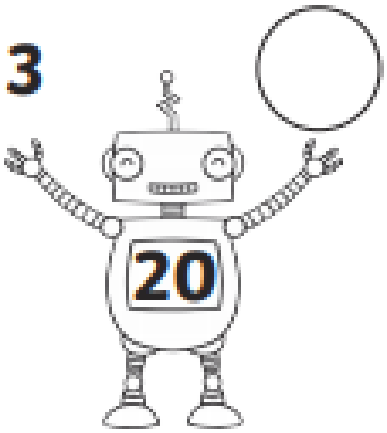


19

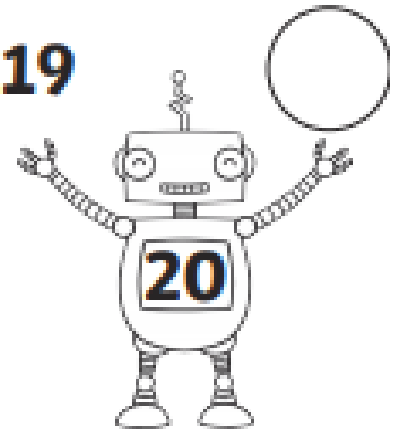


6

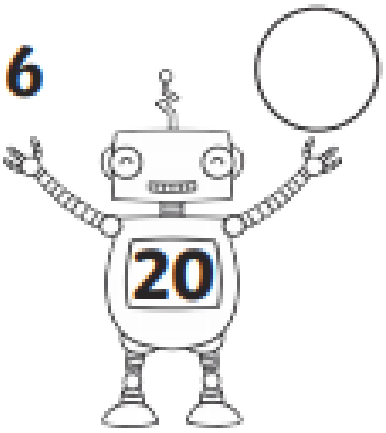


16

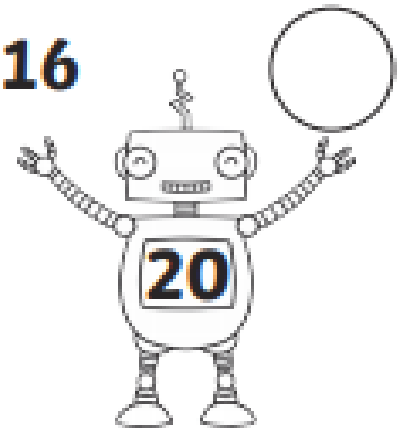


8

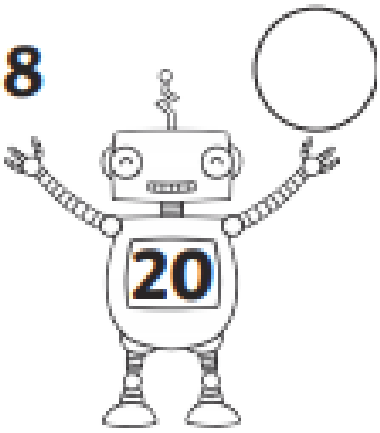

# Number Bonds to 20

Use known number facts to fill in the missing numbers on these bar models.

1.

| 20 | |
|---|---|
| | 8 |

2.

| 20 | |
|---|---|
| 15 | |

3.

| 20 | |
|---|---|
| | 13 |

4.

| 20 | |
|---|---|
| 10 | |

5.

| 20 | |
|---|---|
| | 3 |

6.

| 20 | |
|---|---|
| | 6 |

7.

| 20 | |
|---|---|
| 11 | |

8.

| 20 | |
|---|---|
| 10 | |

9.

| 20 | |
|---|---|
| | 16 |

10.

| 20 | |
|---|---|
| | 2 |

## Challenge- Complete the challenge questions below.

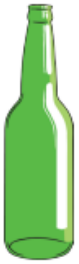

Number Bonds to 20

There are 12 glass bottles on a shelf. The shelf can hold 20 bottles. How many more can I put on the shelf?

| 20 | |
|---|---|
| 12 | ? |

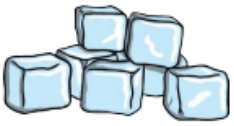

Number Bonds to 20

I have 20 ice cubes. I use 6 ice cubes in a glass of lemonade. How many do I have left?

| 20 | |
|---|---|
| 6 | ? |

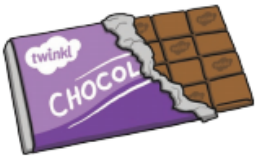

Number Bonds to 20

I have 20 chunks of chocolate. I eat 11 chunks. How many do I have left?

| 20 | |
|---|---|
| 11 | ? |

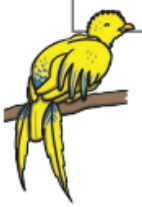

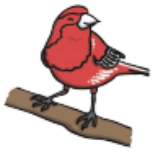

Number Bonds to 20

In my garden, there are 7 red birds and 13 yellow birds. How many birds are there altogether?

| ? | |
|---|---|
| 7 | 13 |

## Create your own question like the above.